Name: _____ Datum: _____

Rechenmauern

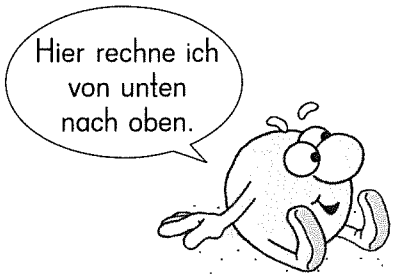

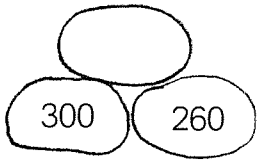

300 + 260 = 560

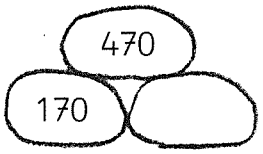

470 –

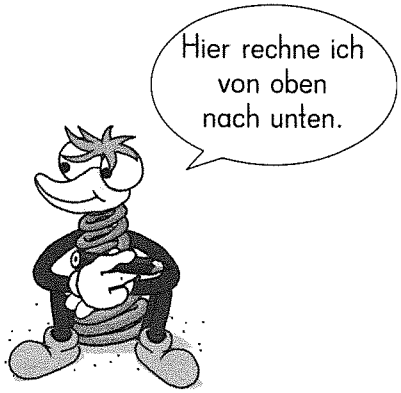

170 = 300

1 Rechne wie Flo.

a)

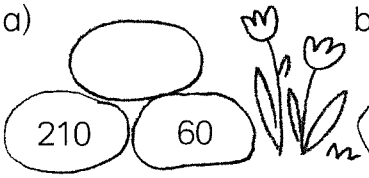

210 + 60 = _____

b)

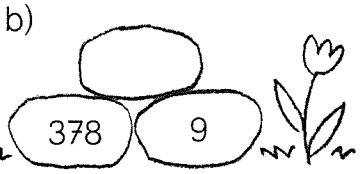

_____

c)

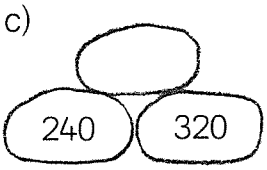

_____

d)

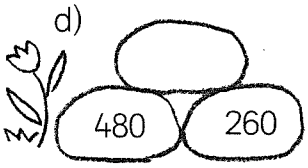

_____

2 Rechne wie Flex.

a)

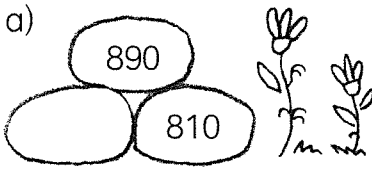

890 – 810 = _____

b)

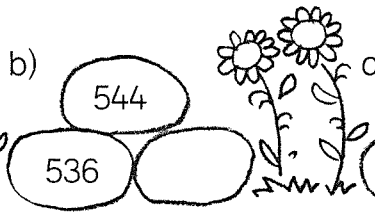

_____

c)

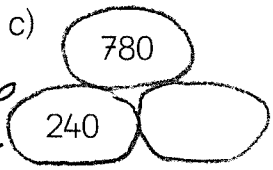

_____

d)

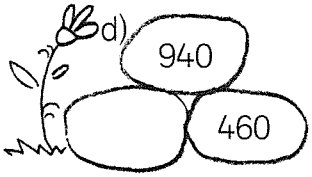

_____

3 a)

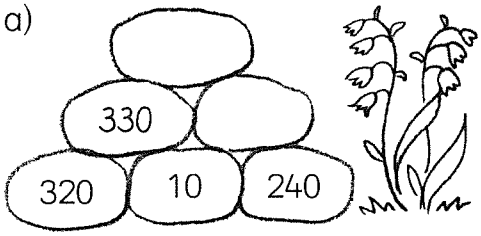

320 + 10 = 330

_____

_____

b)

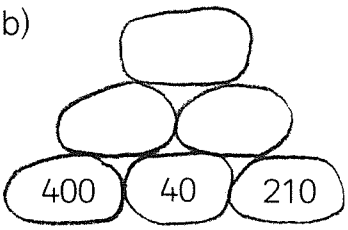

_____

_____

_____

c)

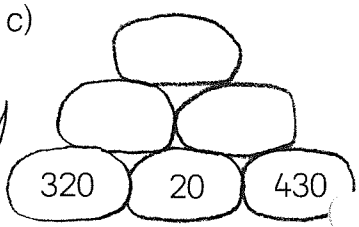

_____

_____

_____

4 a)

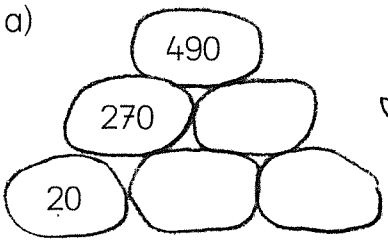

_____

_____

_____

b)

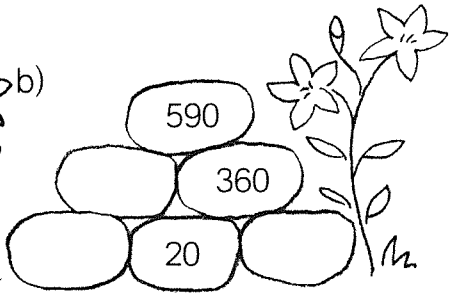

_____

_____

_____

c)

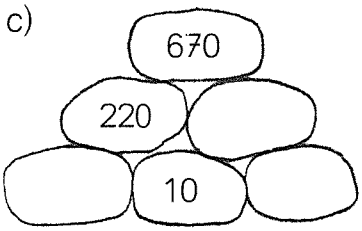

_____

_____

_____

© Bildungshaus Schulbuchverlage